# MEASURES

HELEN JENSEN

FEB WK 3

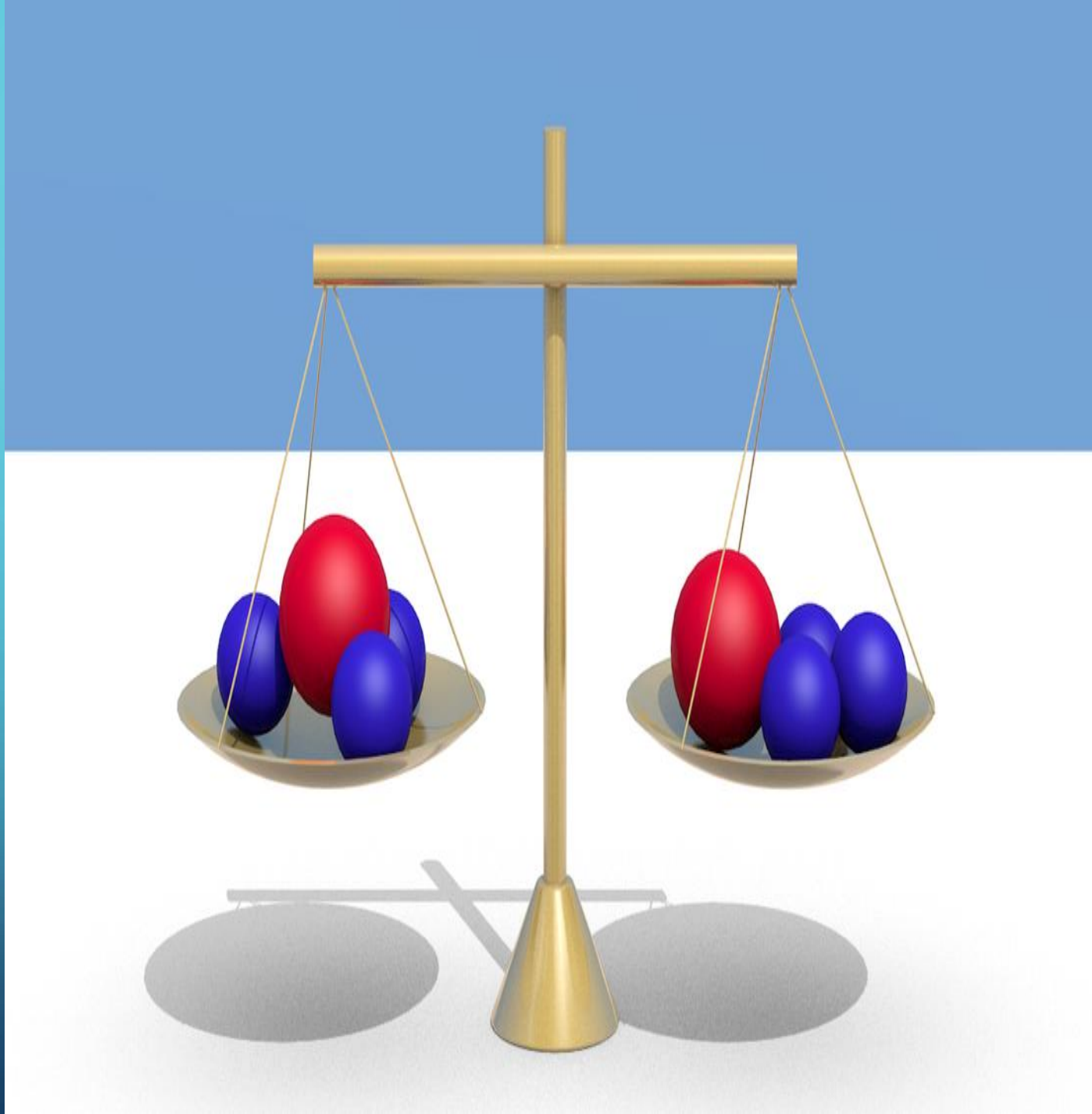

# LO

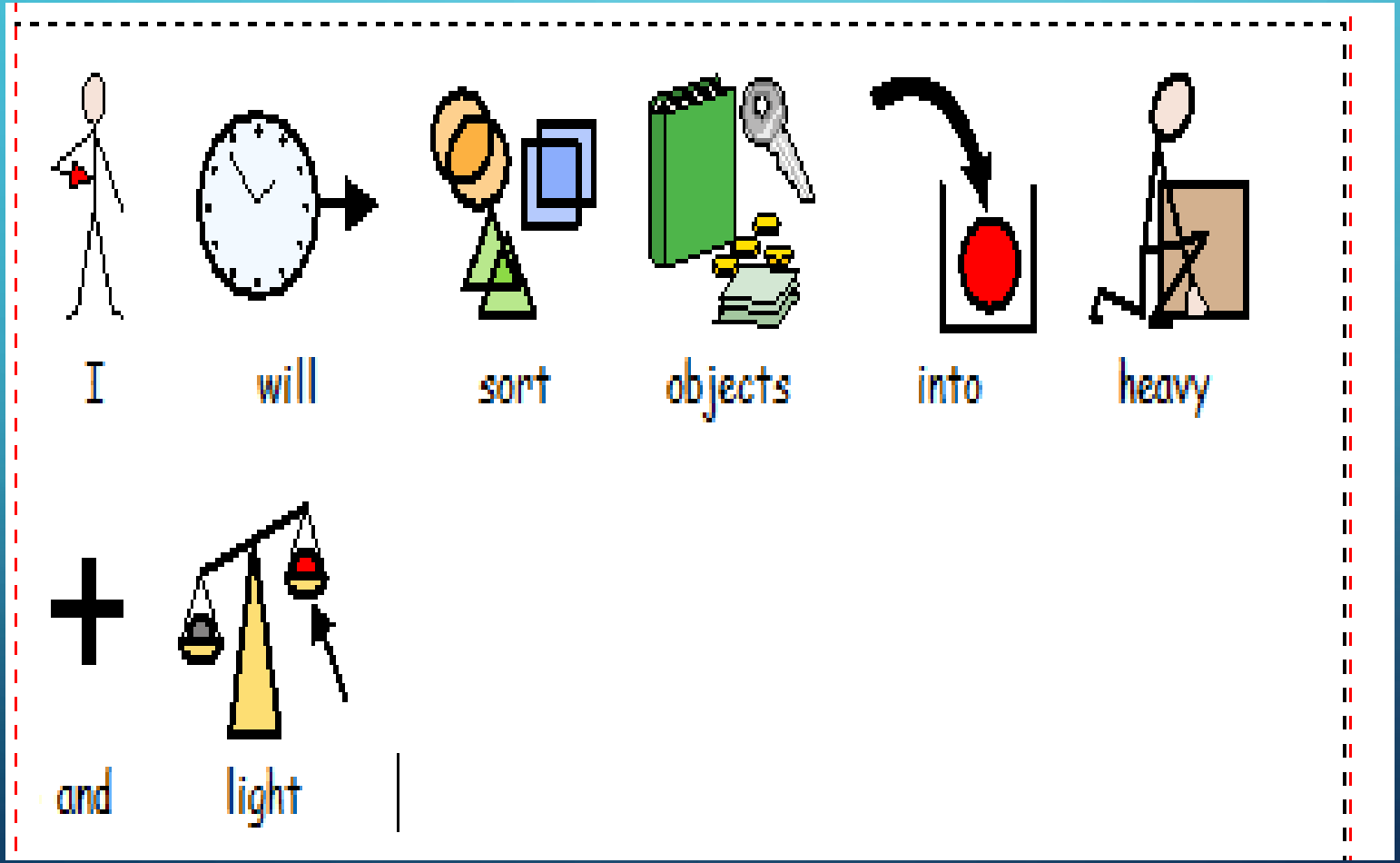

# THIS IS HEAVY

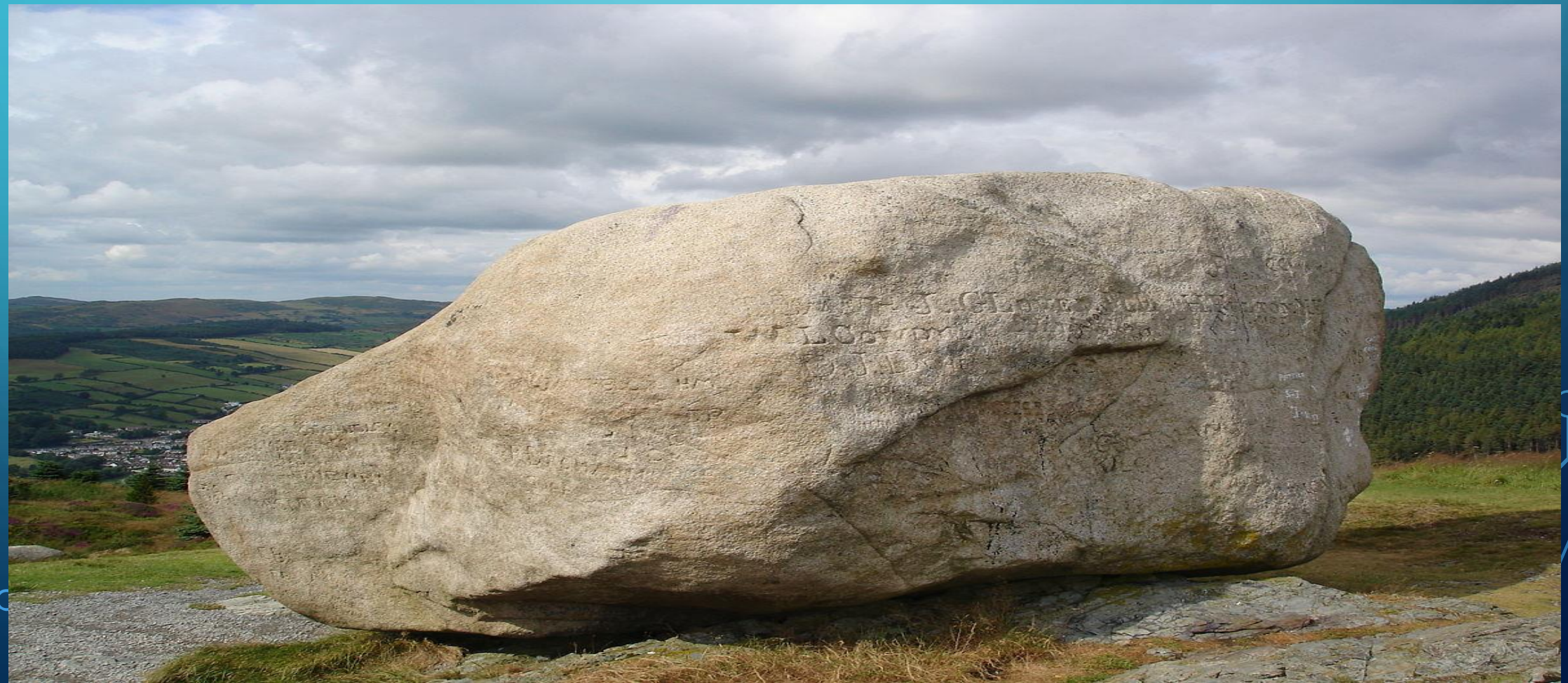

# THIS IS HEAVY

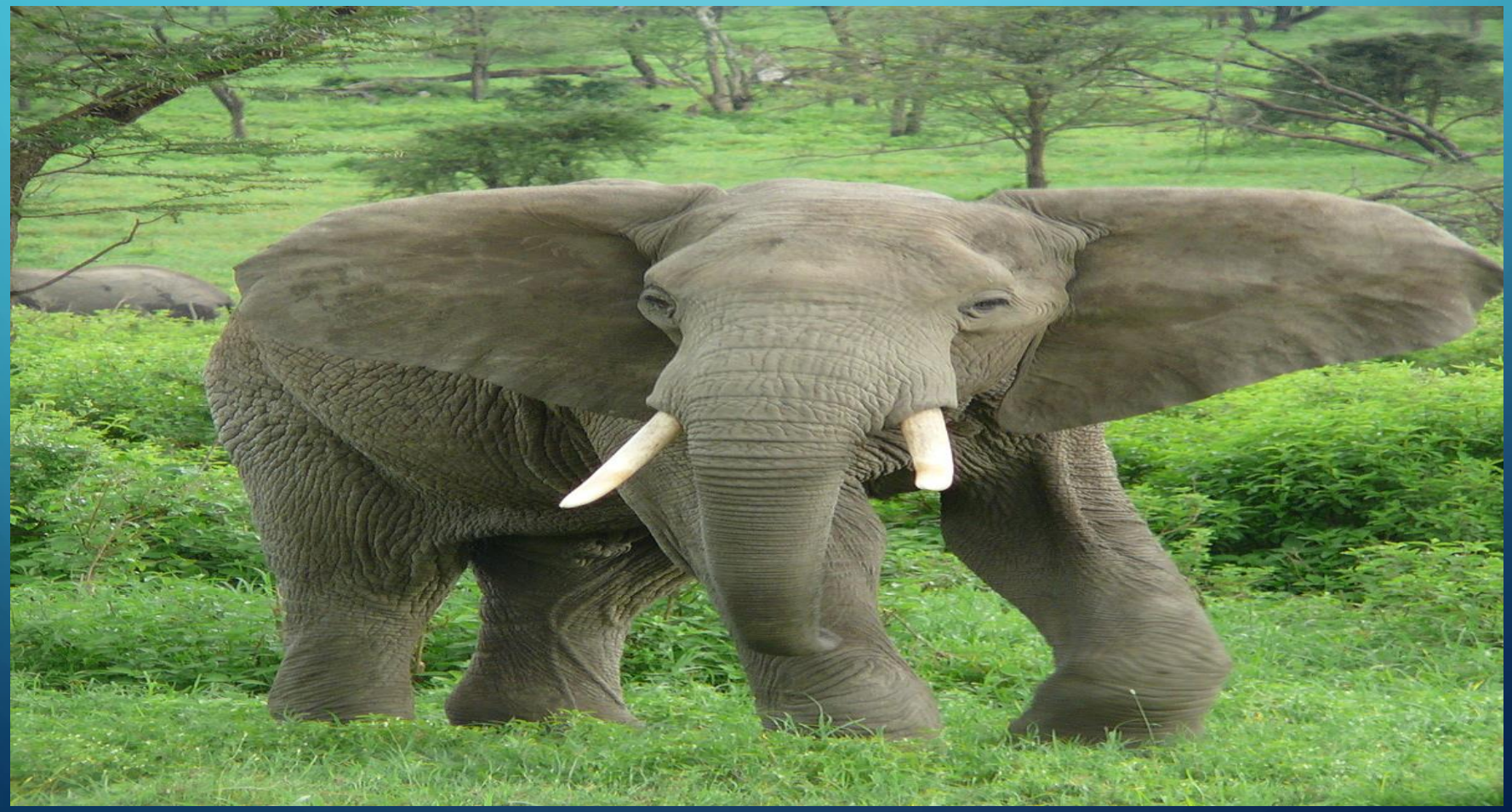

# THIS IS HEAVY

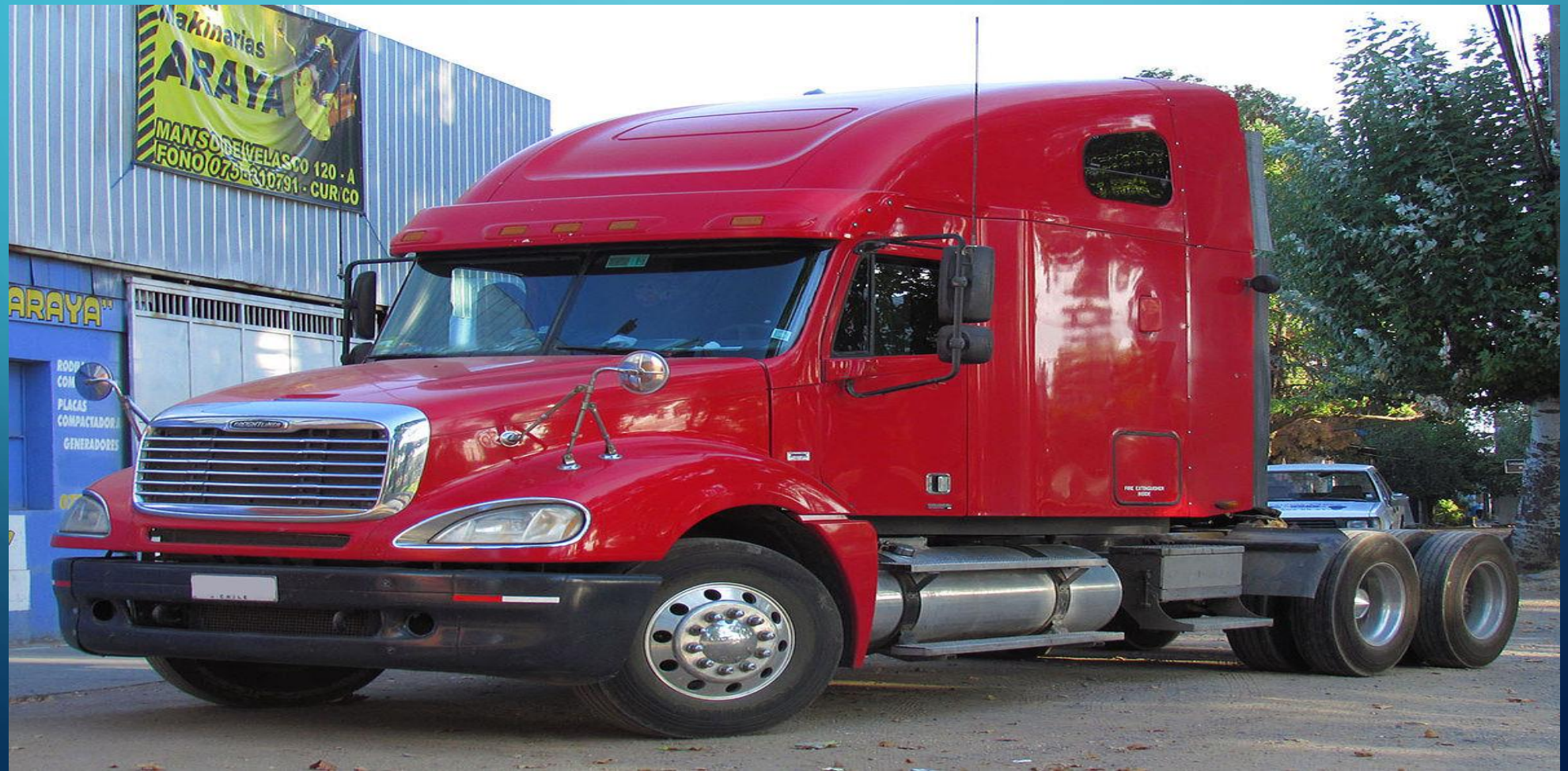

# THIS IS HEAVY

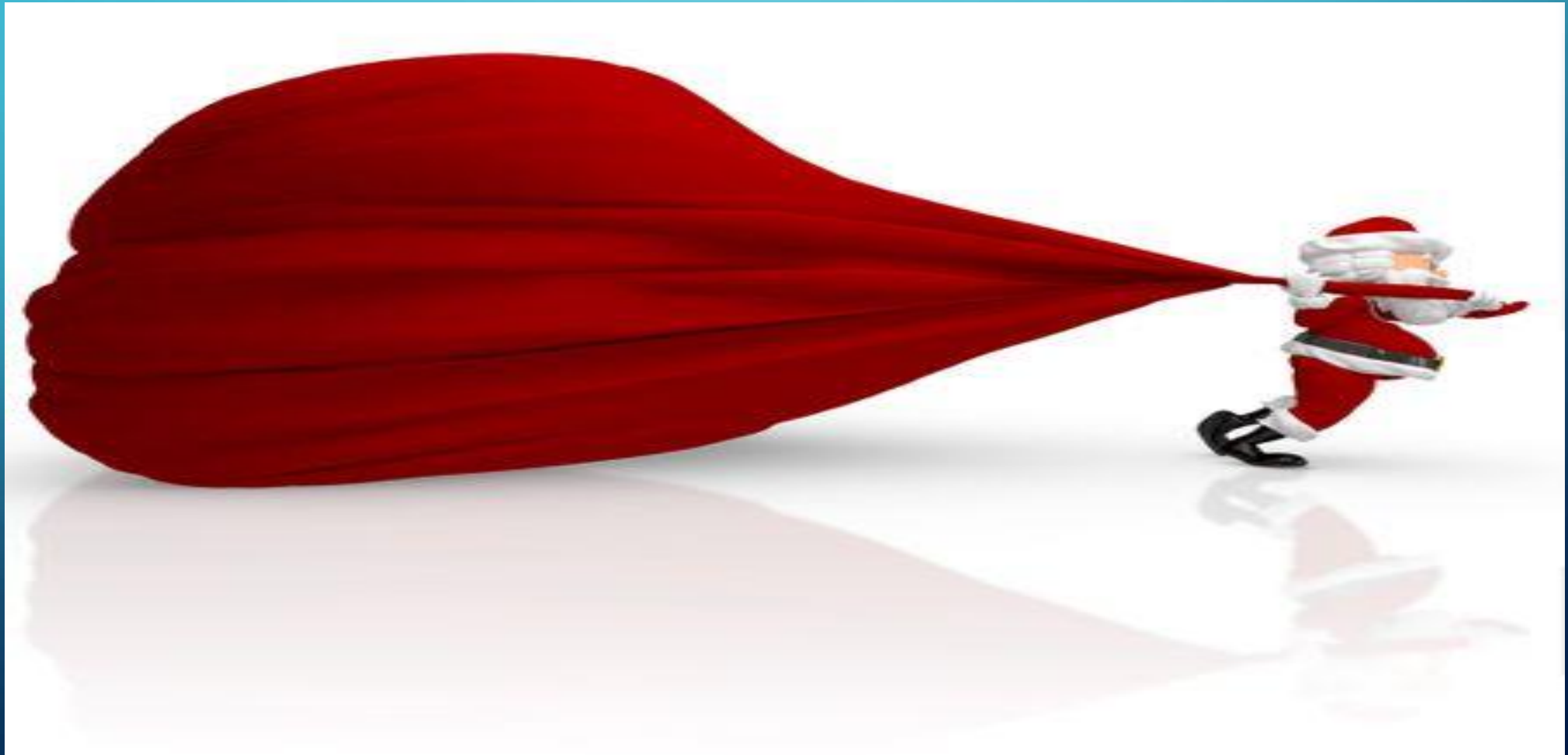

# THIS IS LIGHT

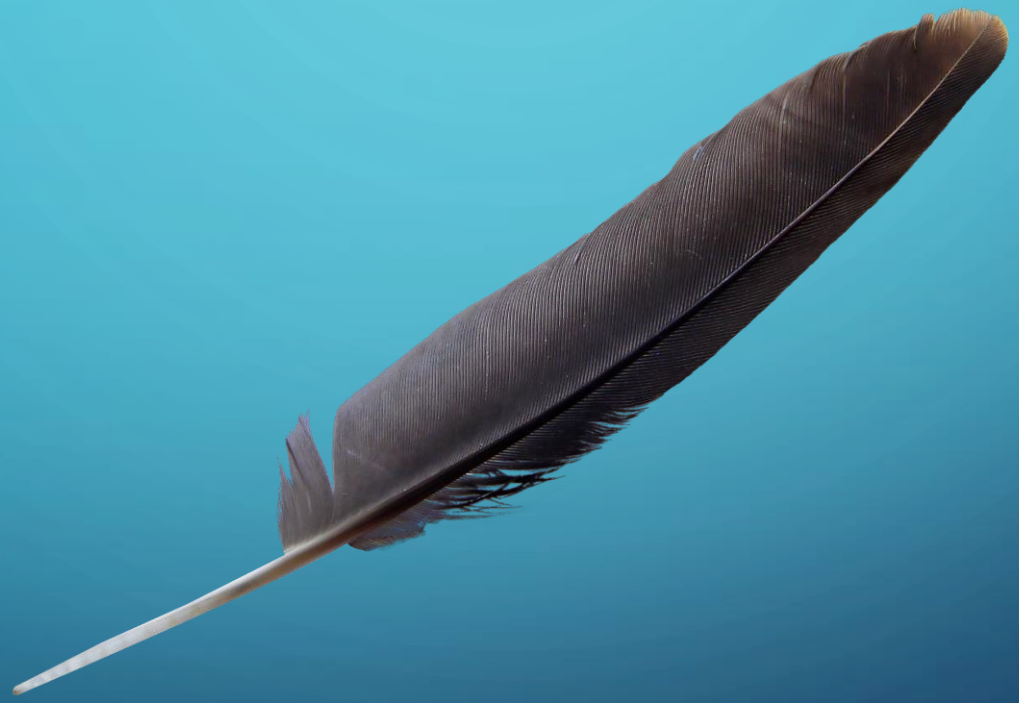

# THIS IS LIGHT

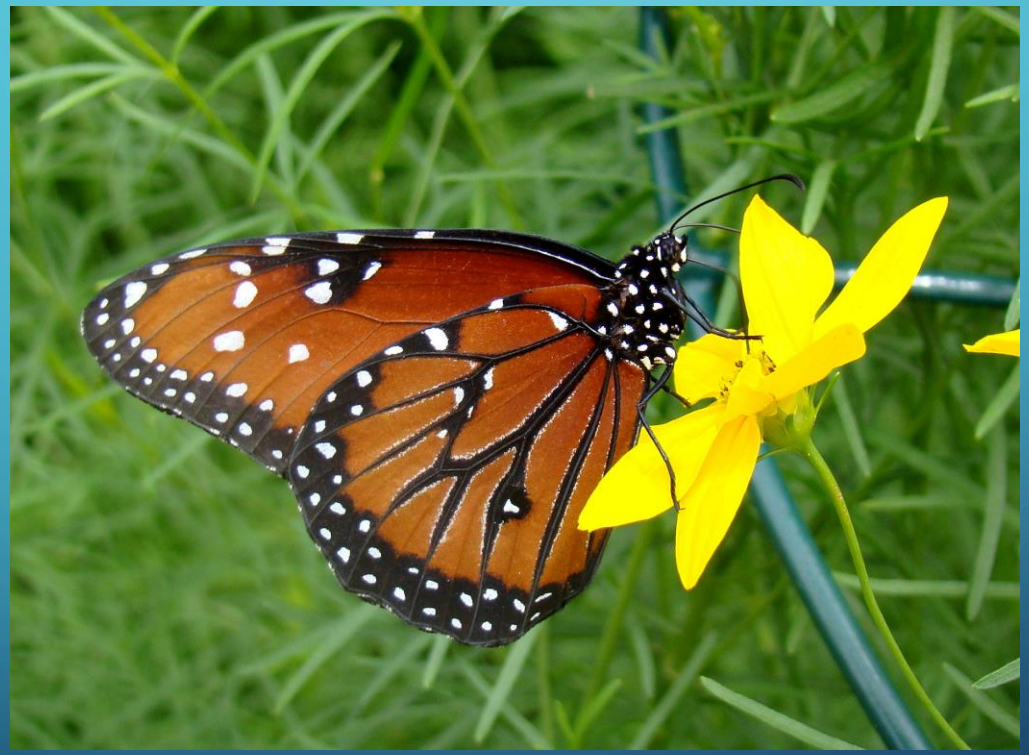

# THIS IS HEAVY

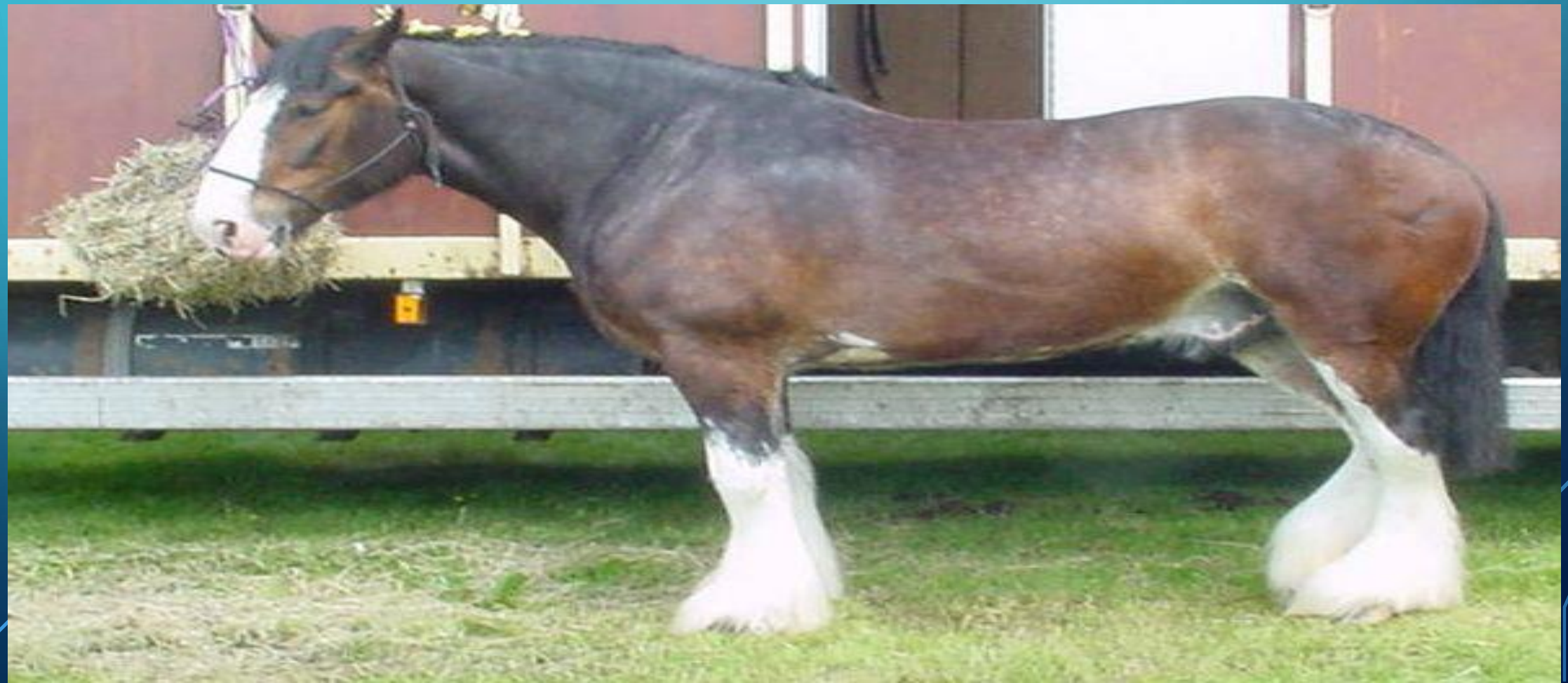

# ROTE COUNTING TO 30 FROM ANY NUMBER

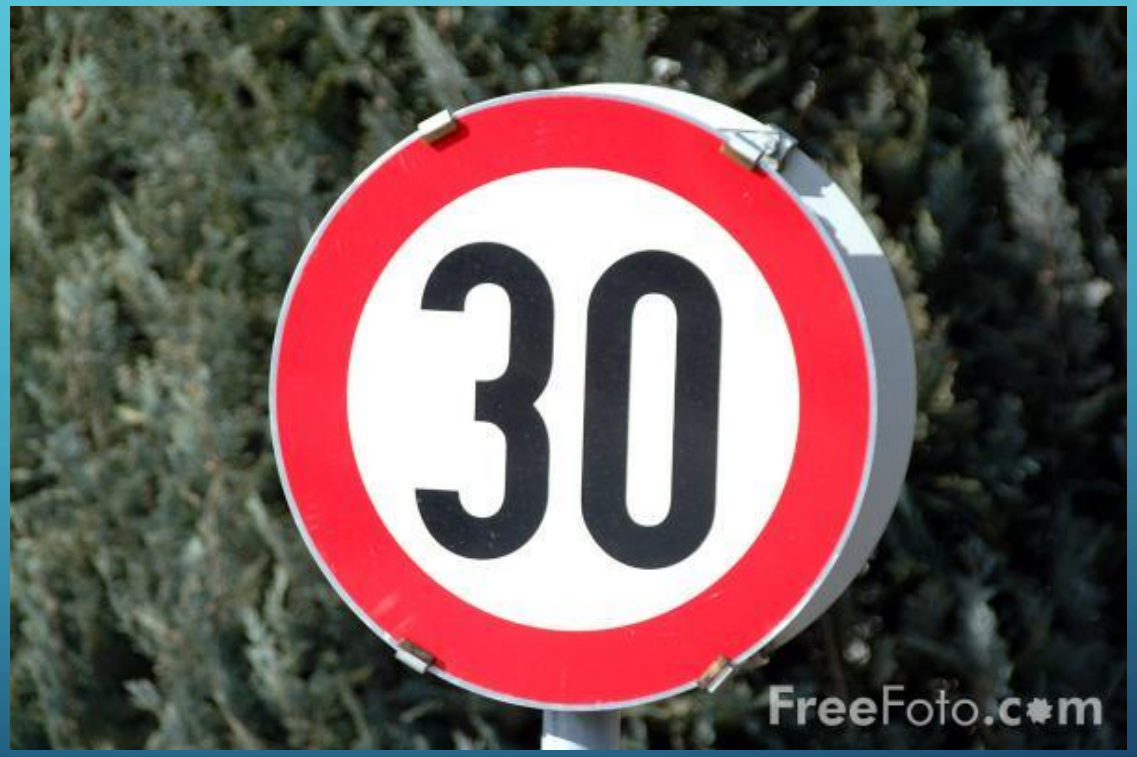

# HOW MANY?

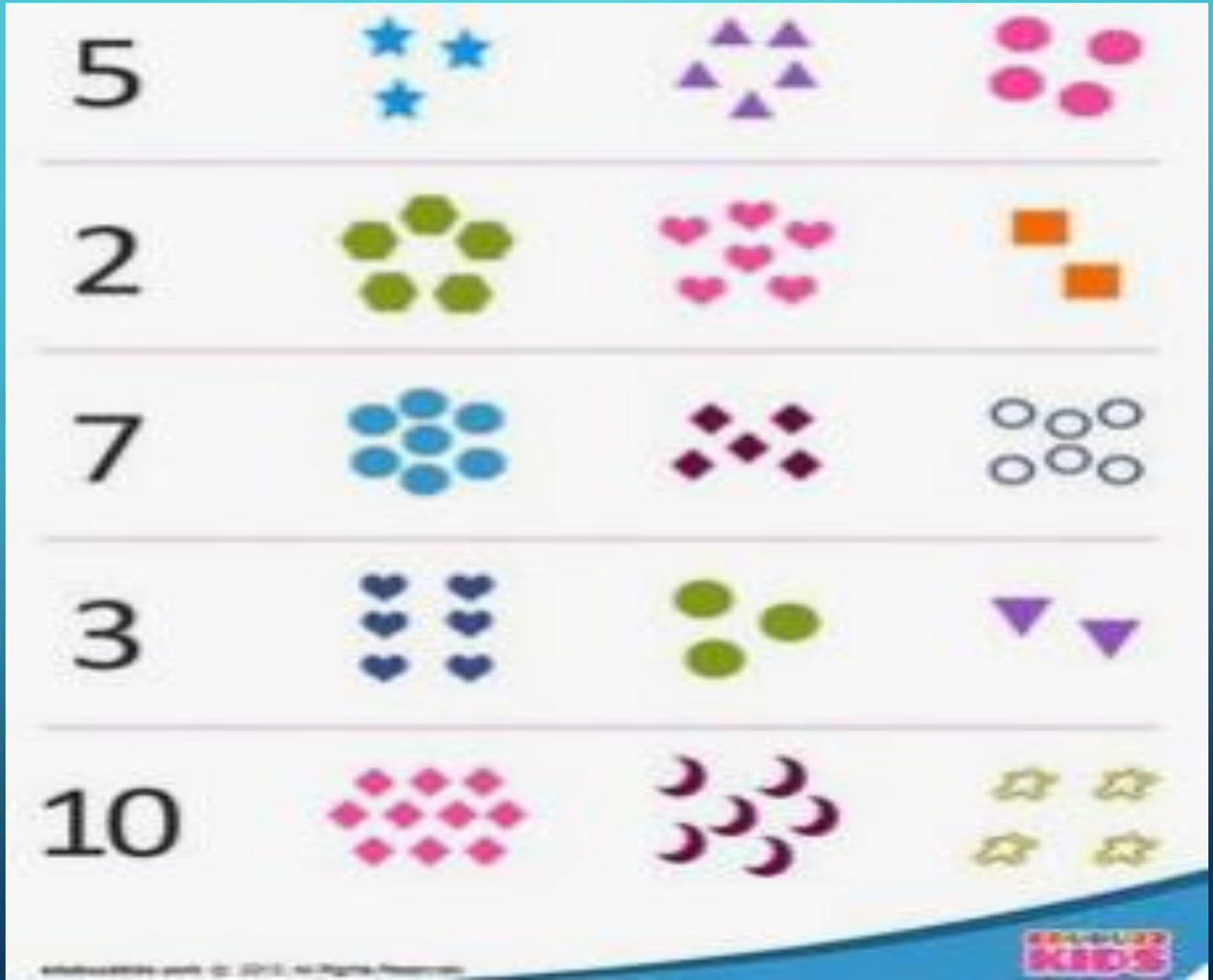

# HOW MANY?

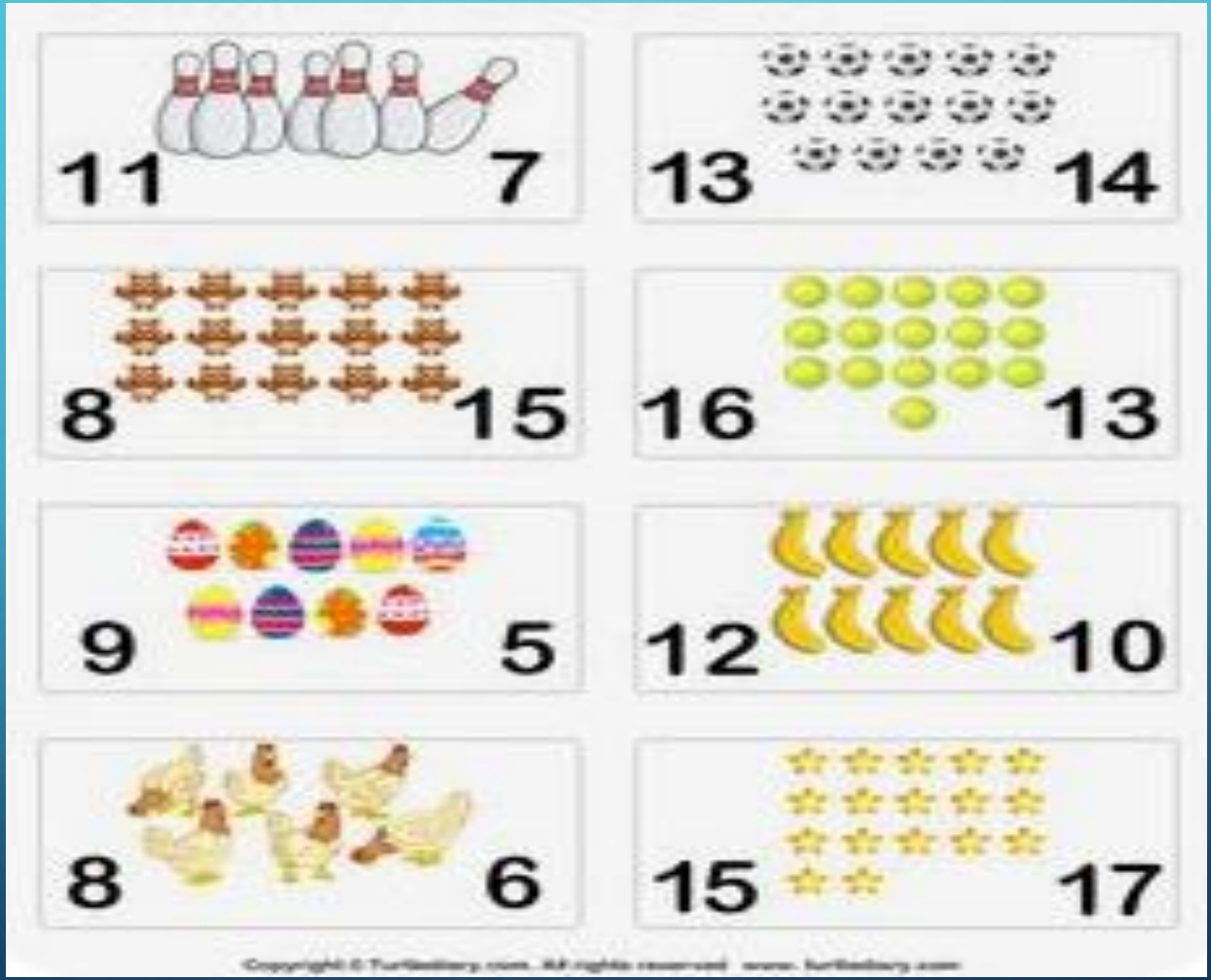

# HOW MANY?

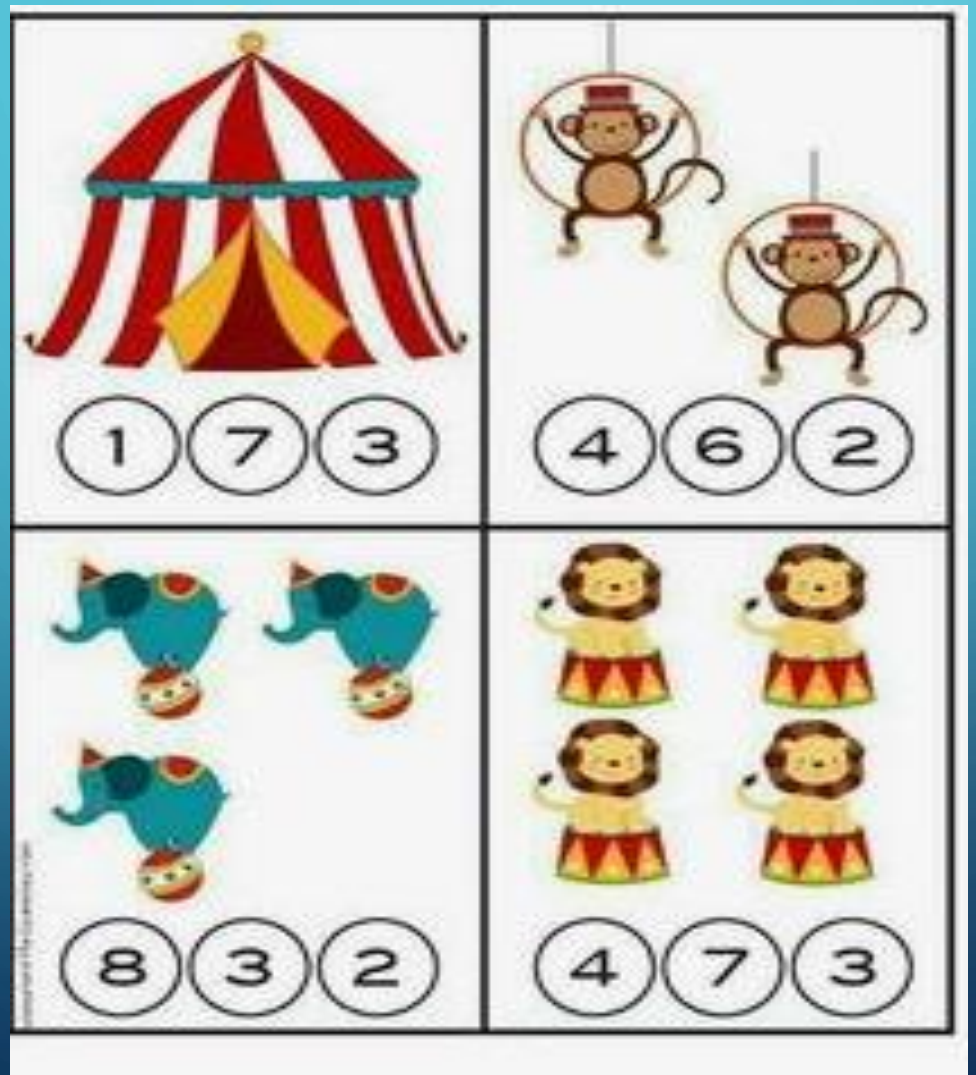

# COUNTING BACK FROM 20

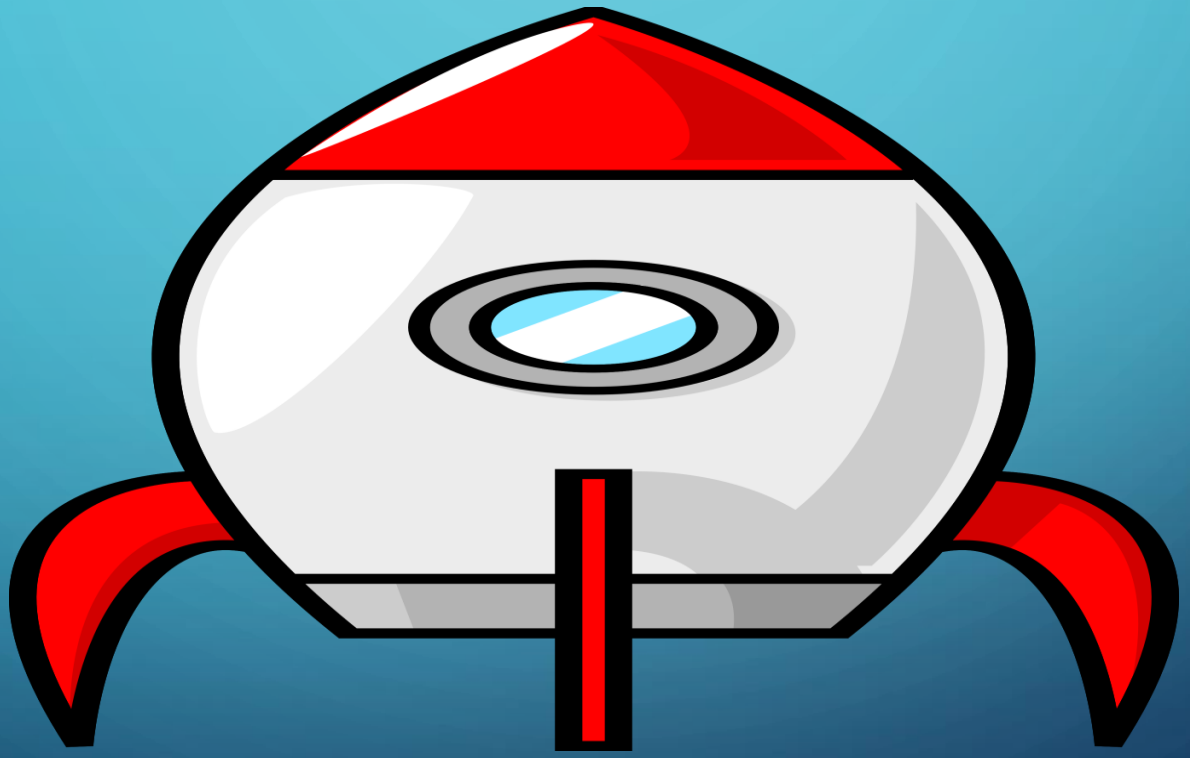

# SEE IF YOU CAN WRITE YOUR NUMBERS 1-10 ON A PIECE OF PAPER OR YOUR IPAD. SEND ME A PHOTO!

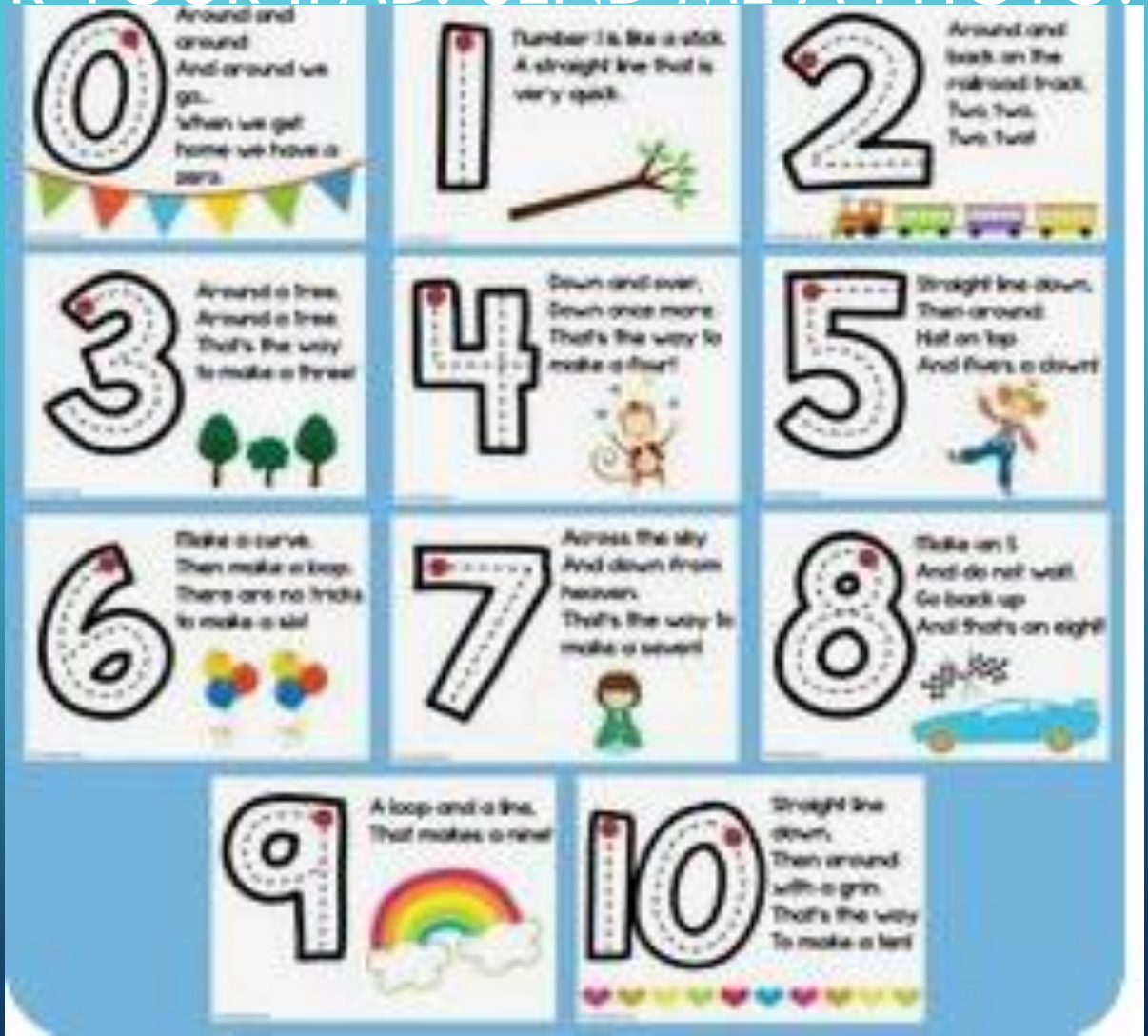

# SORT THREE OBJECTS INTO HEAVY AND LIGHT PILES ON YOUR FLOOR. TAKE A PHOTO FOR ME.

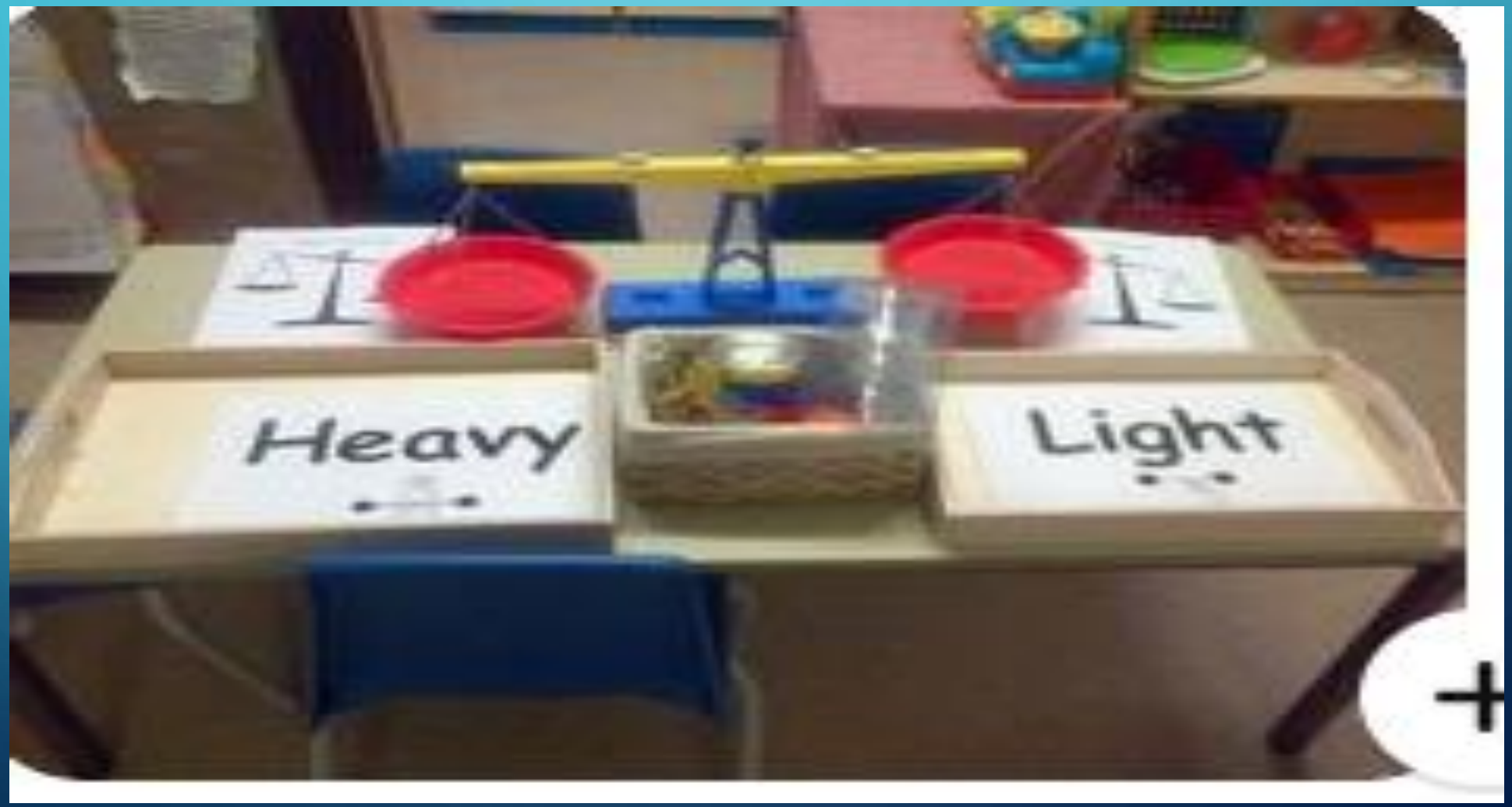

# WHAT DO YOU THINK? COMPARE HEAVY AND LIGHT. WHICH IS HEAVY? WHICH IS LIGHT?

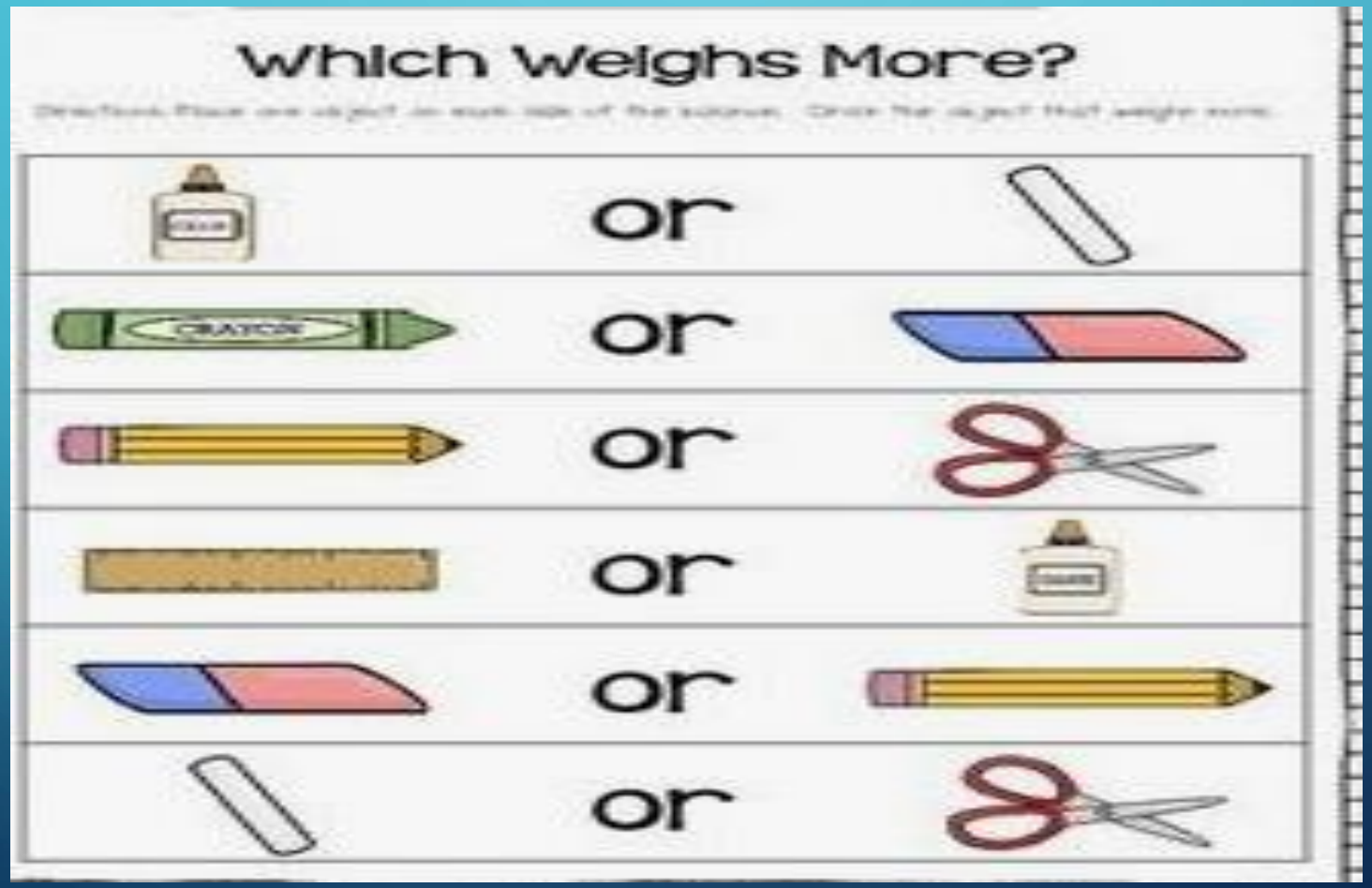